Kaulquappe

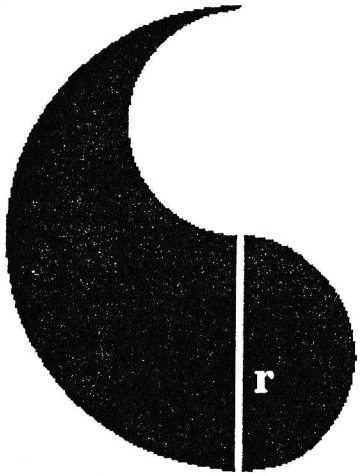

Regenschirm

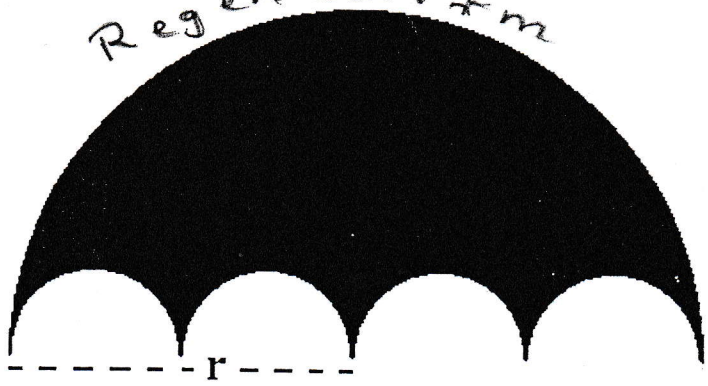

r = 8cm

r = 4cm

Schelm

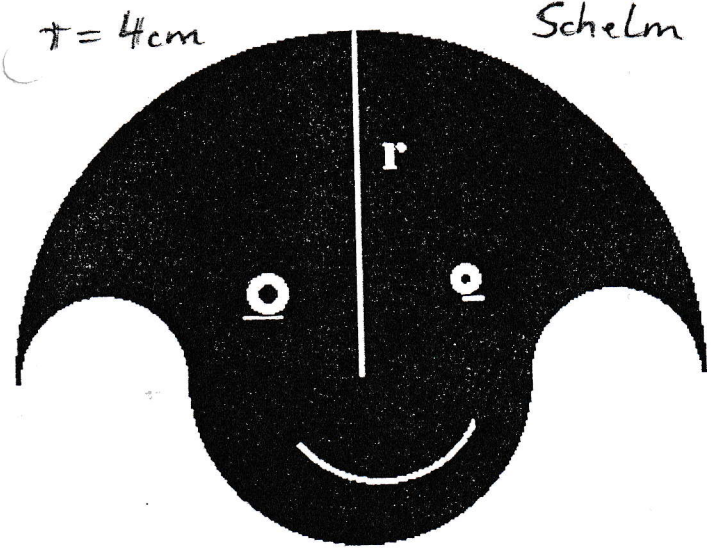

Rochen

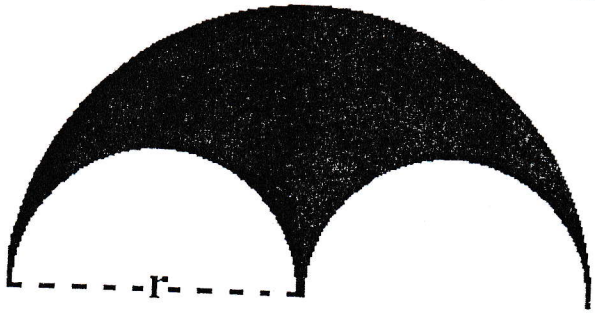

r = 5cm

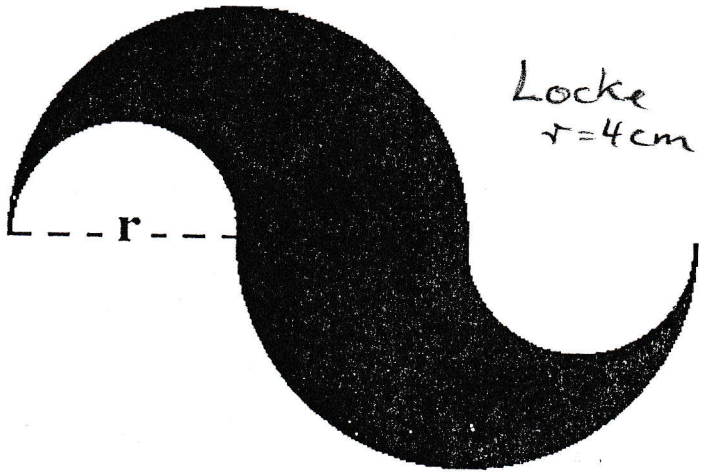

Locke
r = 4cm

Berechne die Flächen

r = 4cm

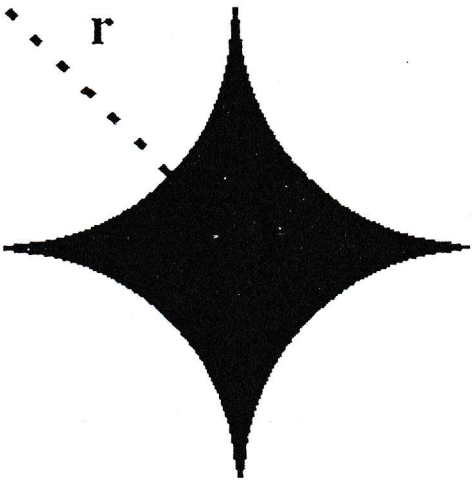

KARO

r = 5cm

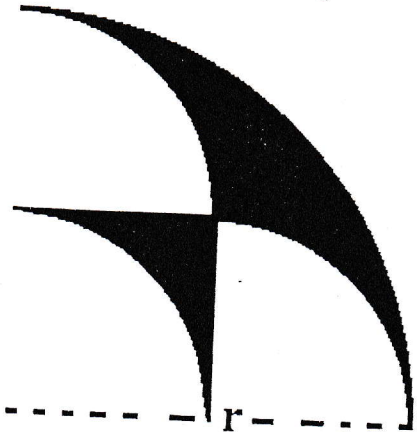

Mauer-
segler